EJERCICIOS

1

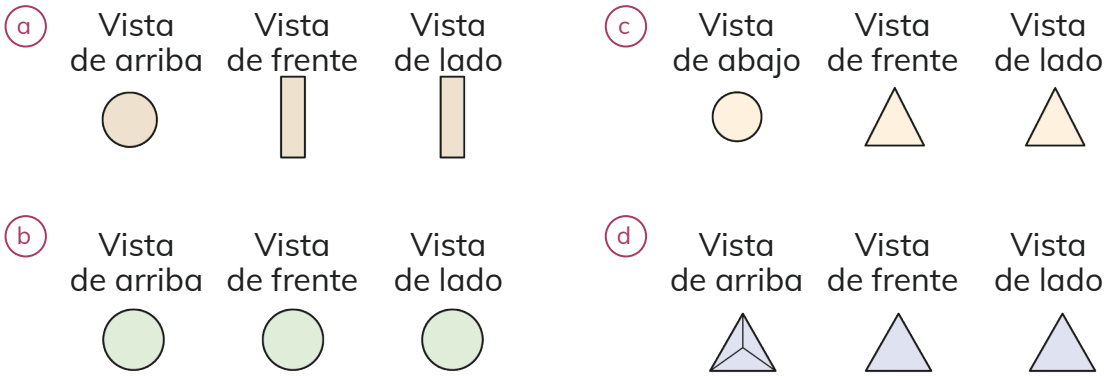

¿Qué figuras 3D tienen las siguientes vistas?

2

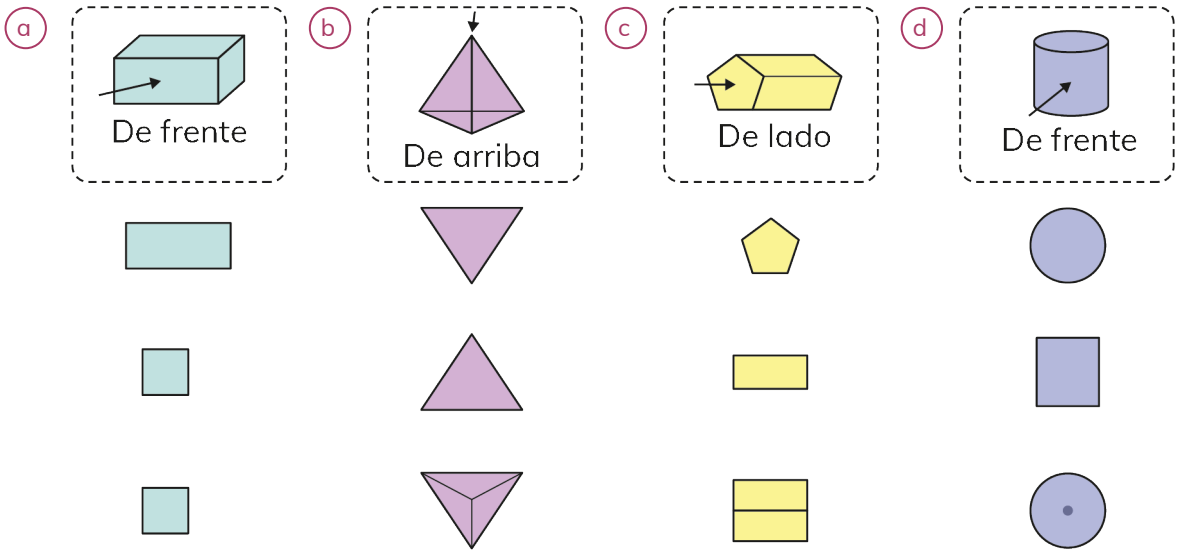

Para cada figura 3D, identifica la vista indicada por la flecha.

3

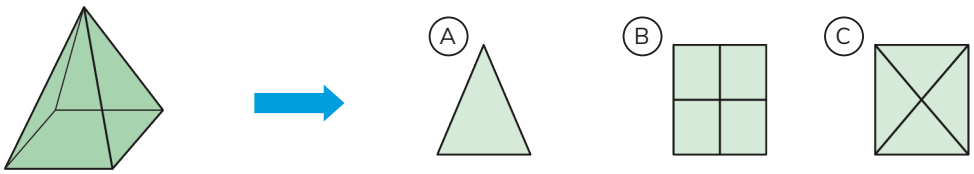

¿Qué observas desde arriba? Explica.

Tickets de salida página 92 · Tomo 2